Défi maths cycle 2 n°9

A moitié

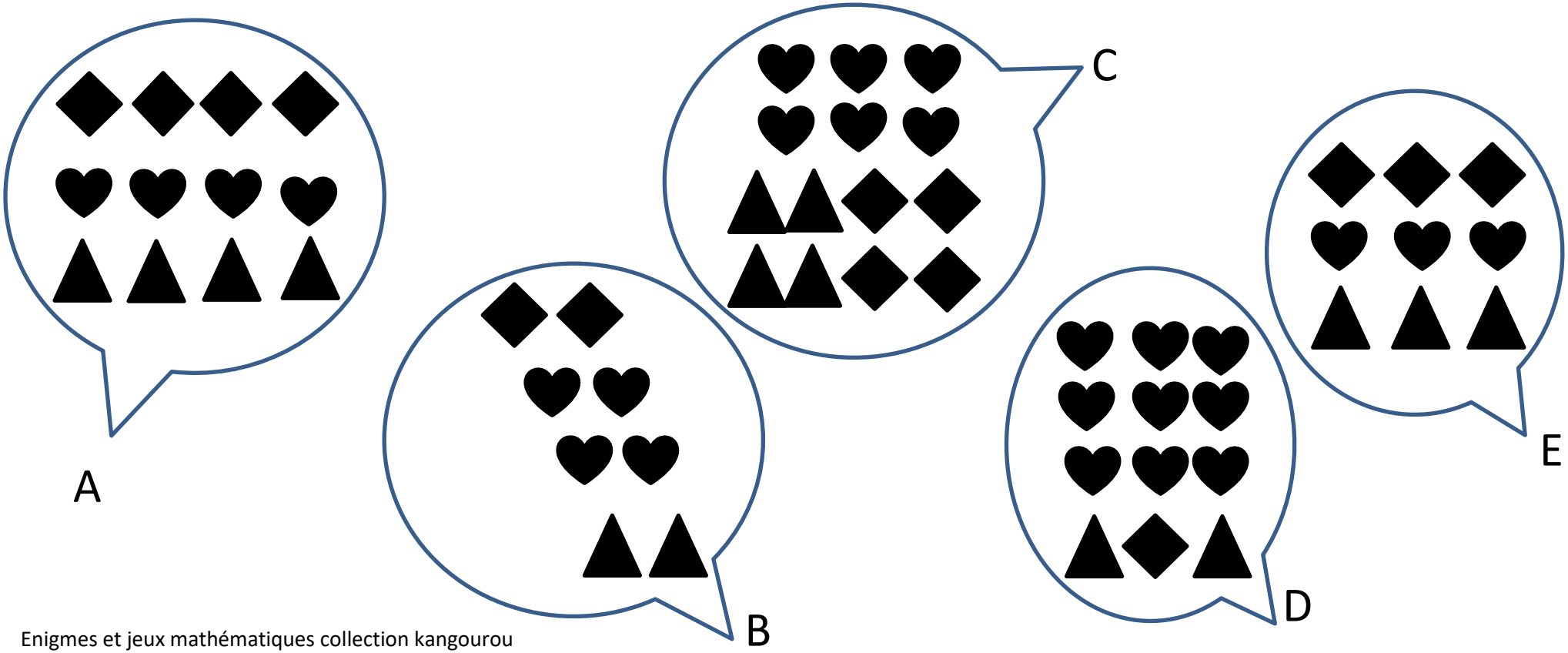

Dans un de ces schémas, il y a exactement la moitié des dessins qui sont des cœurs. Lequel ?