Défi maths cycle 1 n°8

Jeu de formes

Niveau 1

Un carré, un rond et un triangle doivent se trouver dans chaque ligne et dans chaque colonne.

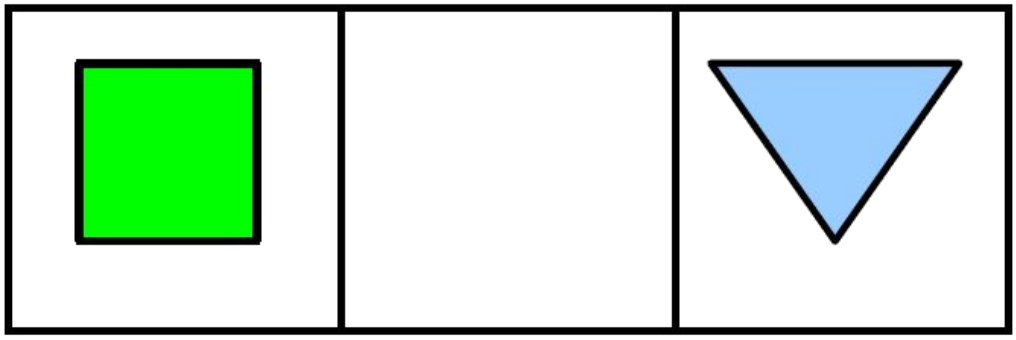

Dans cette ligne, il manque un…

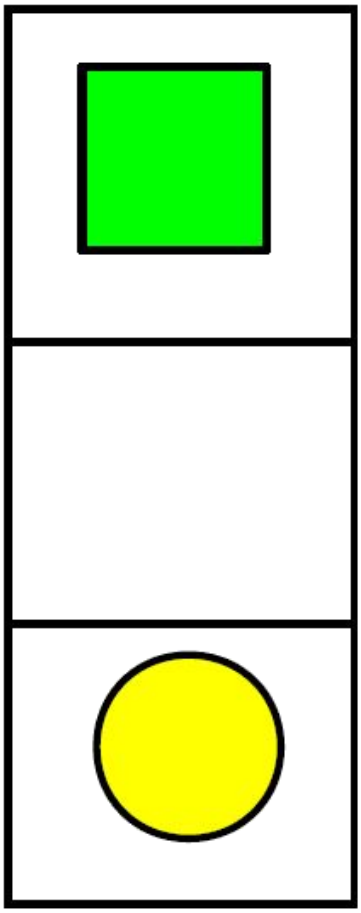

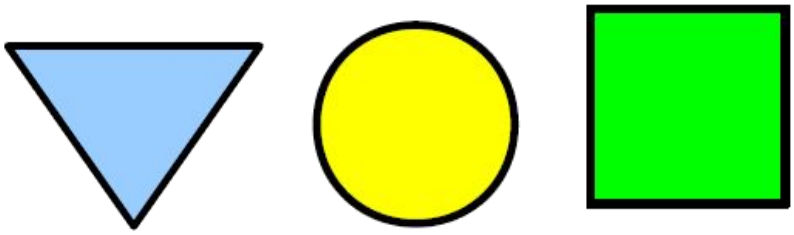

Dans cette colonne, il manque un :

Niveau 2

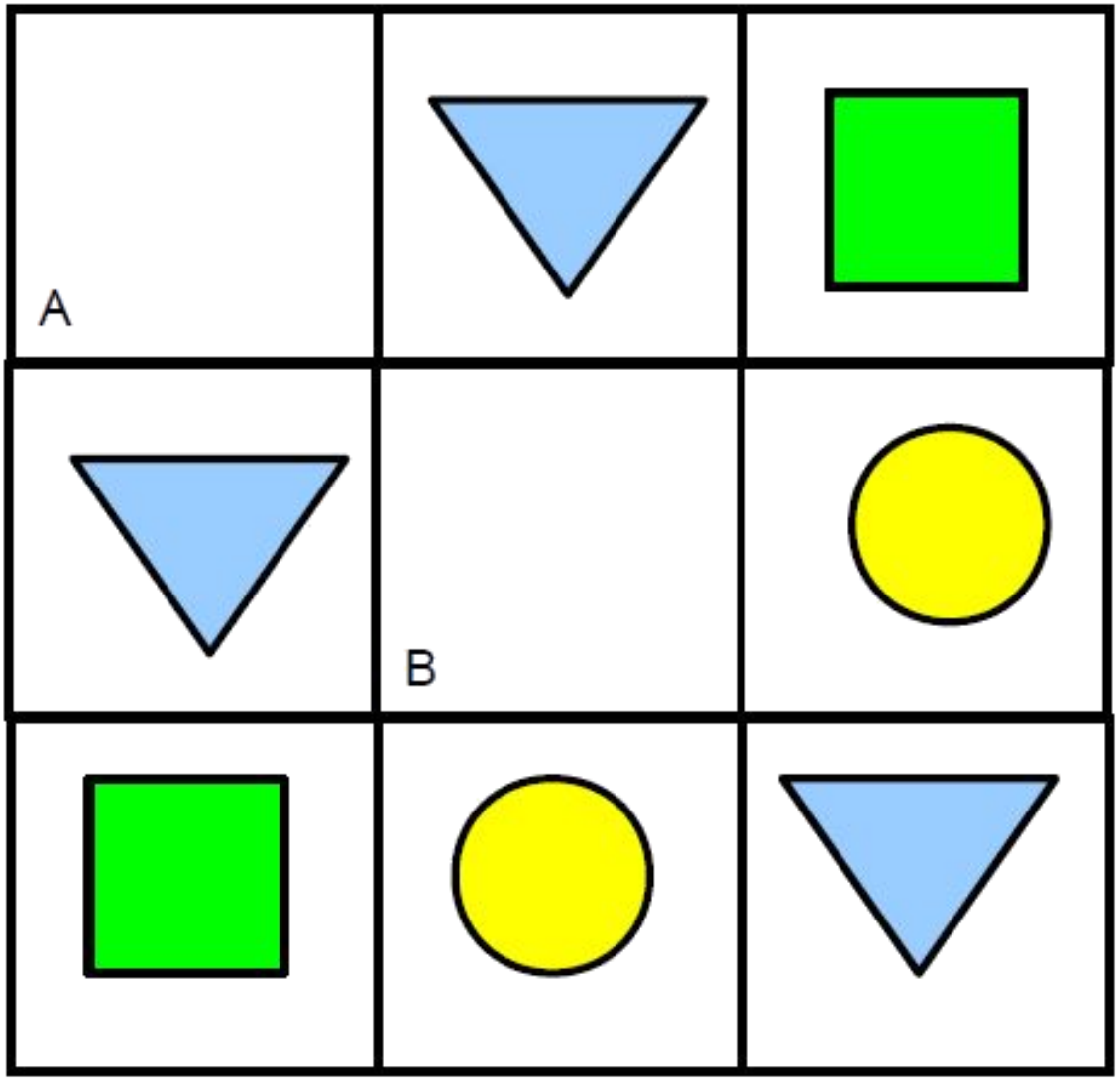

Un carré, un rond et un triangle doivent se trouver dans chaque ligne et dans chaque colonne.

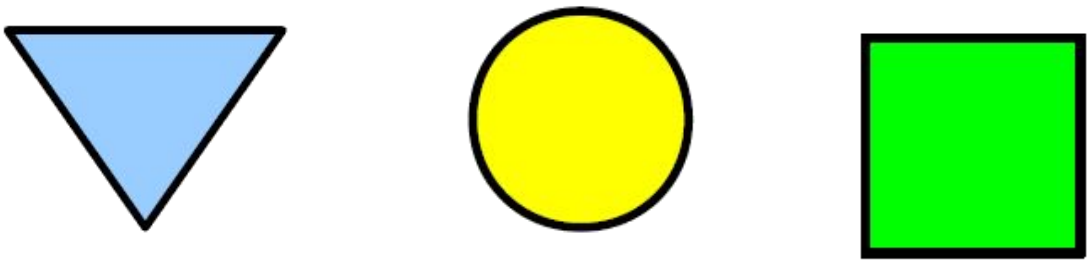

Le carré va dans la case…….

Niveau 3

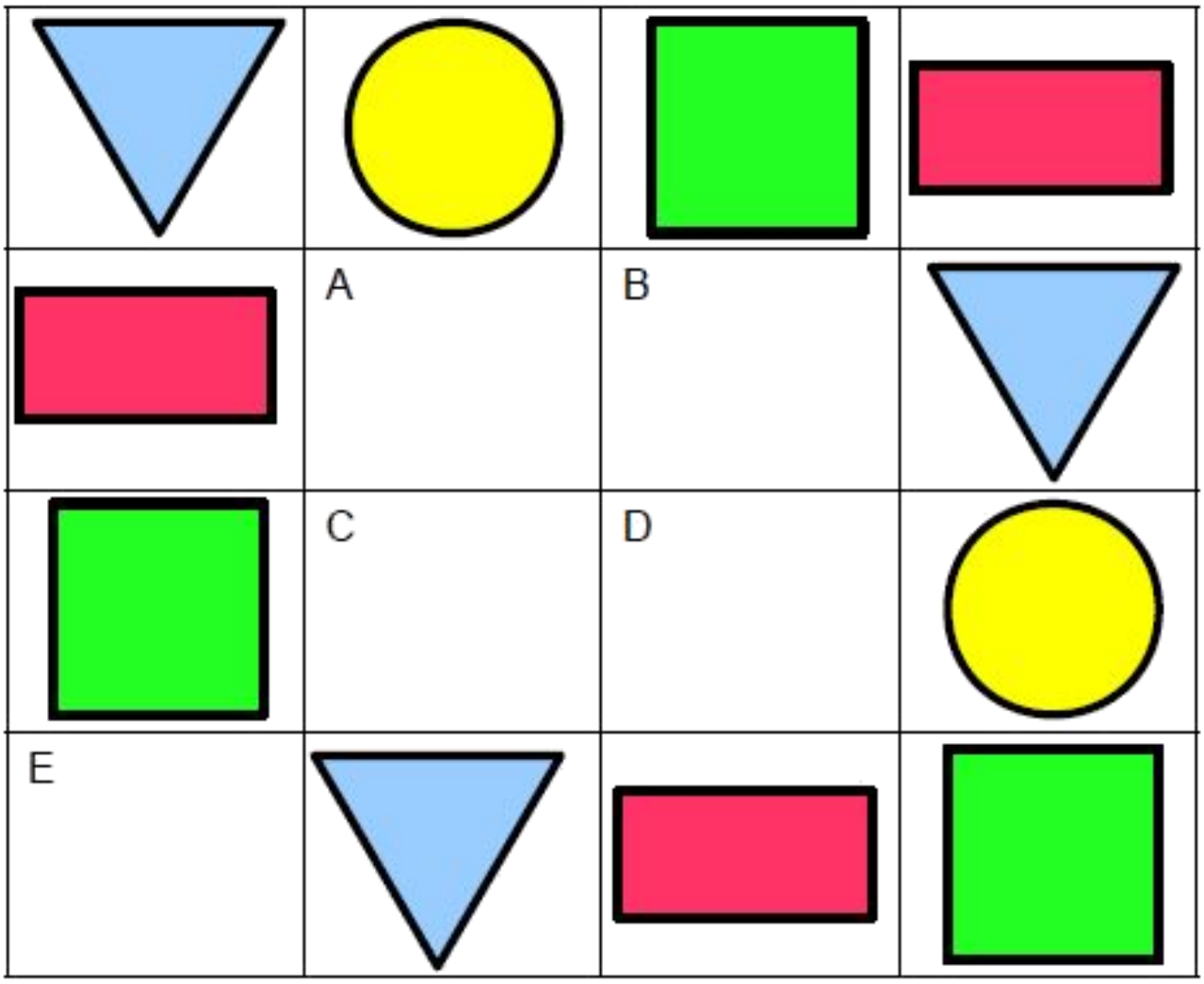

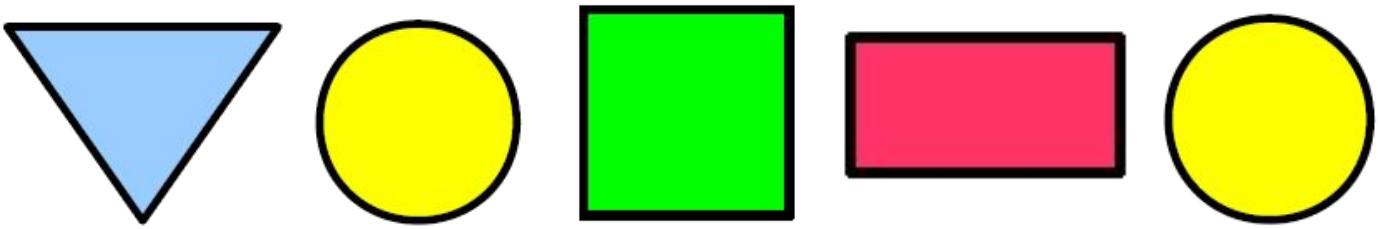

Remets les formes au bon endroit.